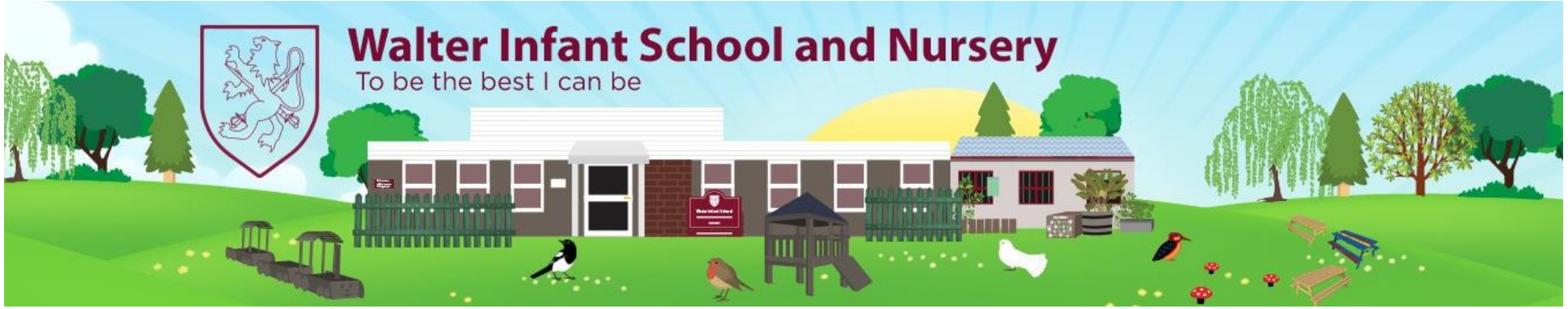

Home Learning Year 1
February 18th 2022
Storm Eunice Emergency Closure

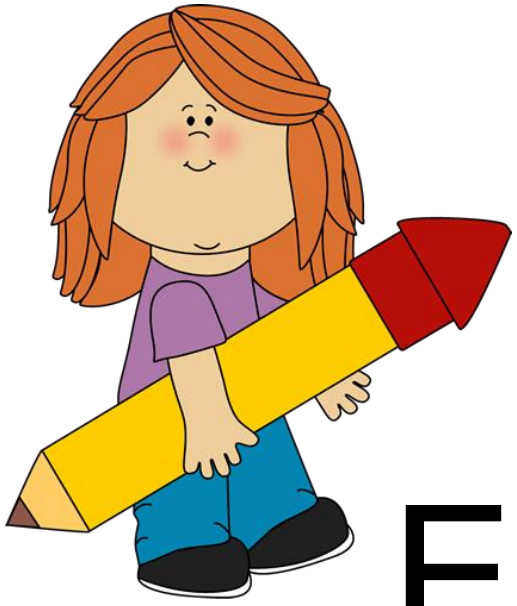

English Work

LI: I can write a factsheet about myself.

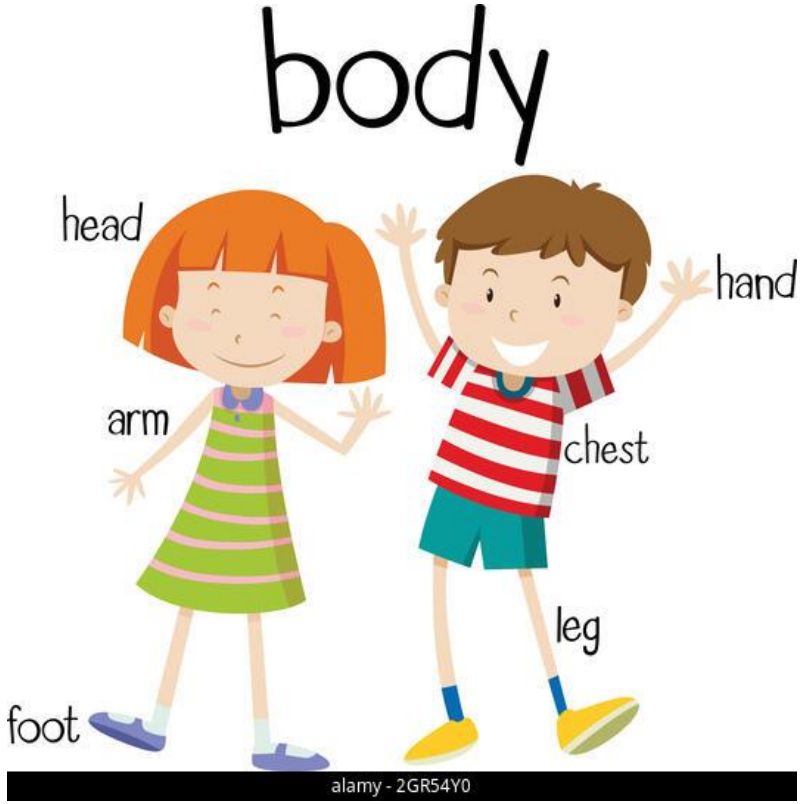

Today we are going to continue our learning all about the amazing human body. How many parts of the body can you point to name?

Facts!

Today you are going to write some facts about yourself using statement sentences. What could you write about yourself?

Statements are the most common type of sentence. They **tell the reader a fact or idea about a single topic**. They must always end in punctuation, usually a full stop.

Statement

A statement is a telling sentence.
It tells the reader something.

An example of a statement:

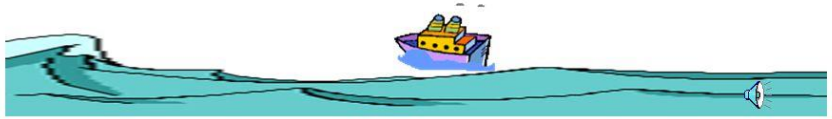

The ship sailed across the ocean.

A statement starts with a capital letter and ends with a period.

What facts could you share?

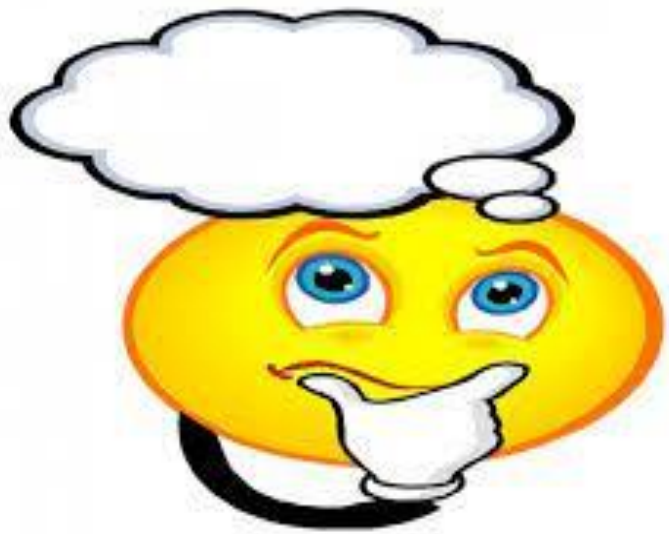

How old are you?

What month of the year were you born?
What is your favourite colour?

What do you like to eat?

Do you have any hobbies?

What colour is your hair?

Can you think of any other exciting pieces of information you can share?

Activities/Resources

1. Draw and colour in a picture of yourself.
2. Label as many parts of the body as you can
3. Write some statement sentences about yourself. Remember say your sentence, count the words, repeat 3 times before you write it.

I have included a phonics mat to help with your spelling and a writing template. You may want to have a go at making your own information booklet!

Good luck and have fun!

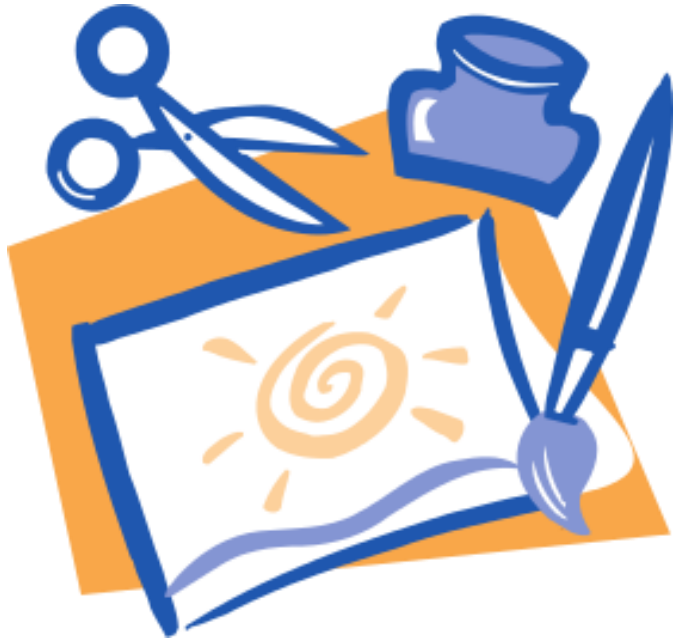

s	a	t	p	i	n	m
d	g	o	c	k	ck	e
u	r	h	b	f	ff	l
ll	ss	j	v	w	x	y
z	zz	qu	ch	sh	th	ng
ai	ee	igh	oa	oo	oo	ar
or	ur	ow	oi	ear	air	ure
er	ay	ou	ie	ea	oy	ir
ue	aw	wh	ph	ew	oe	au
ey	a_e	e_e	i_e	o_e	u_e	

Common Exception Words

I	no	the	to	go	into
he	are	she	her	we	was
me	all	be	they	you	my

said	little	have	one	like
were	so	there	do	what
some	when	come	out	oh
Mrs	Mr	people	their	called
looked	asked	could		

Conjunctions

but	if	when
because	or	and

All About Me!

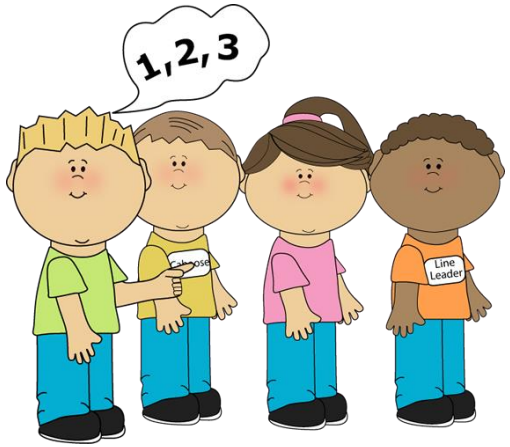

Maths Work

LI: I can solve problems involving addition and subtraction and read the time using an analogue clock

Crack the code

= 2	= 5	= 10	= 8	= 3	= 4

Use the code above to solve the calculations below.

a) + =

b) + =

c) + =

d) + =

e) + =

f) + =

g) + =

h) + =

i) + =

j) + =

k) + =

l) + =

m) + =

n) + =

o) + =

Adding Coins

What amount is in each money jar? Add or combine the values together, start with the largest number or value coin.

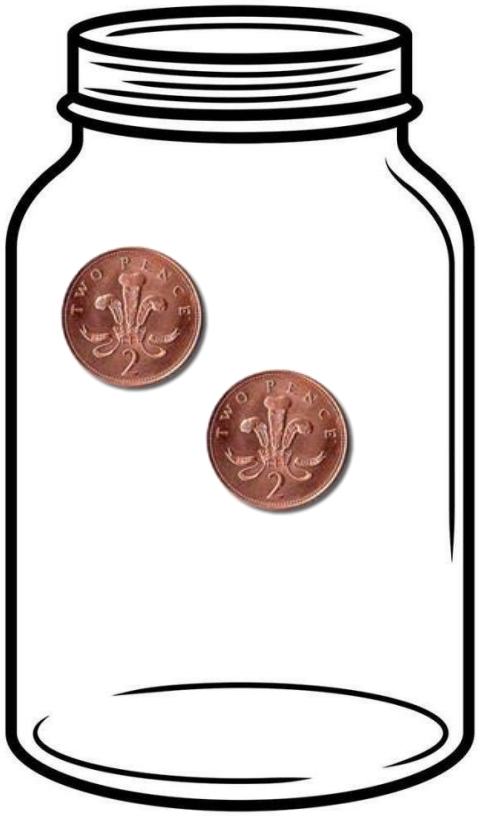

p

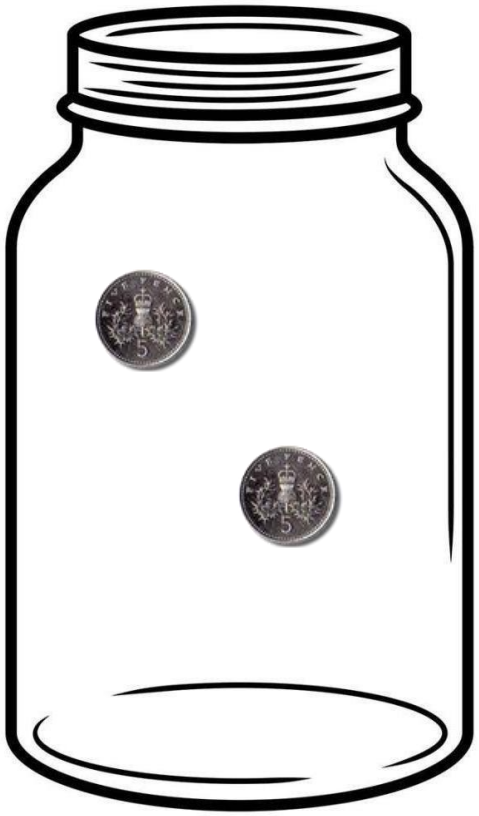

p

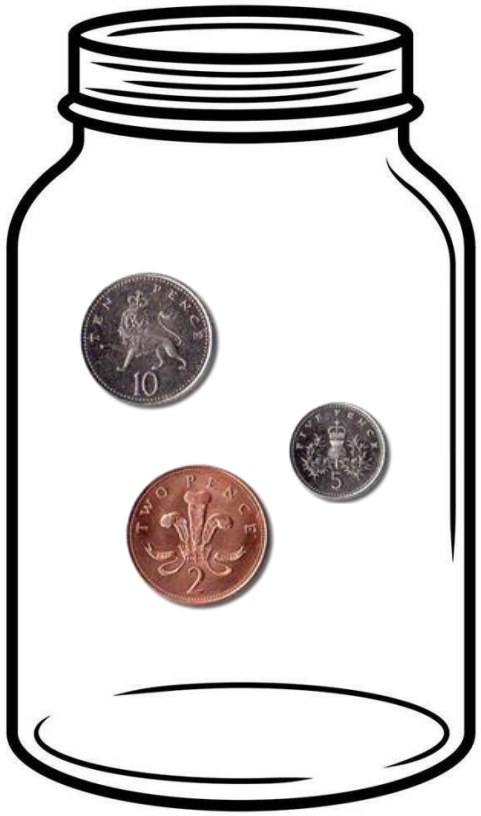

p

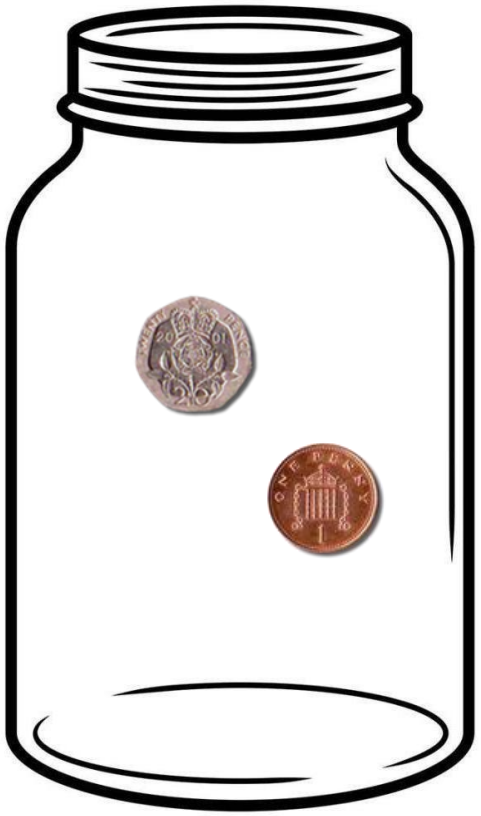

p

Adding Coins

What amount is in each money jar? Add or combine the values together, start with the largest number or value coin. Remember to use your knowledge of counting in multiples of 2's, 5's and 10's

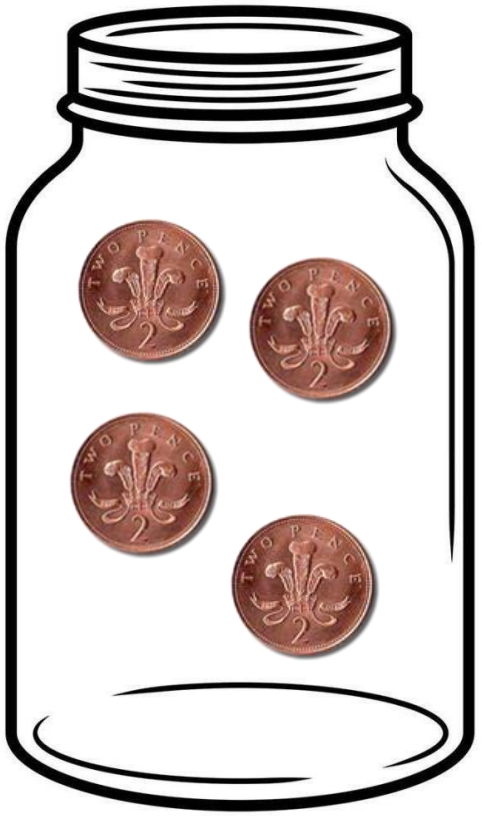

p

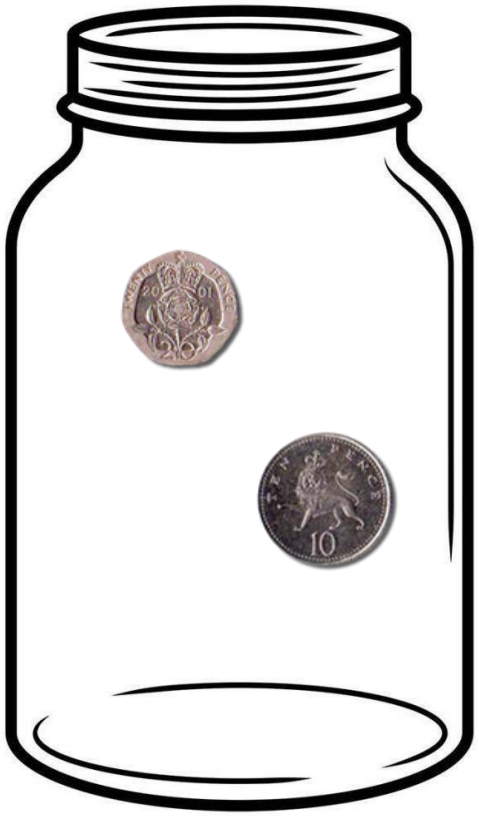

p

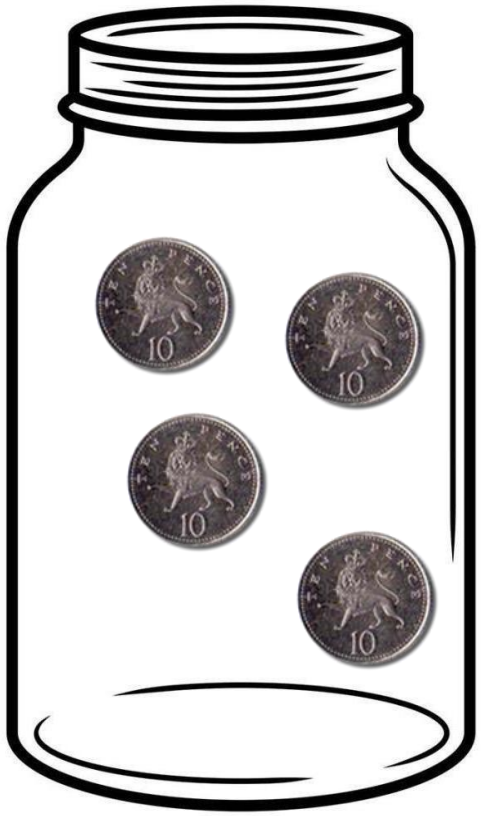

p

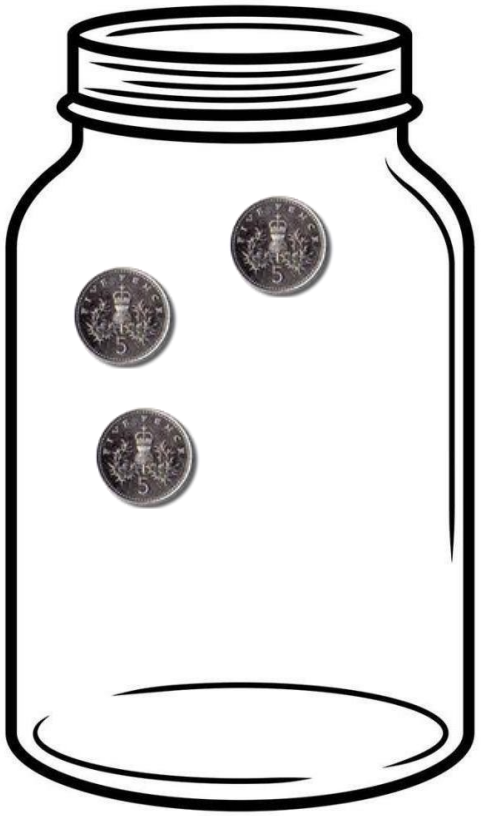

p

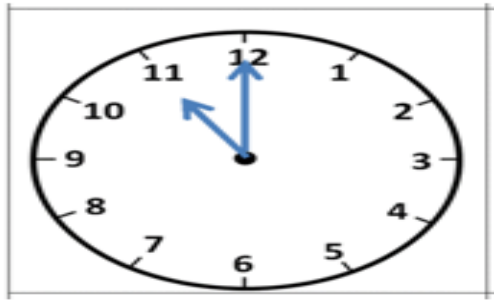

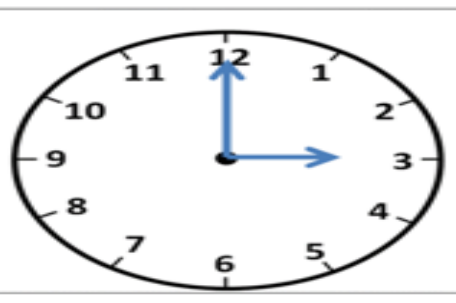

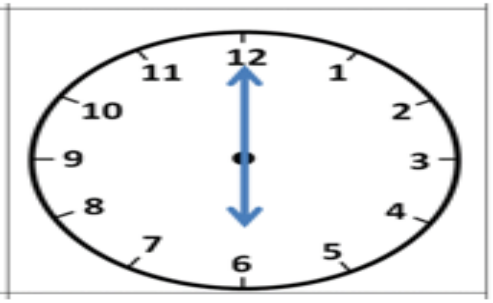

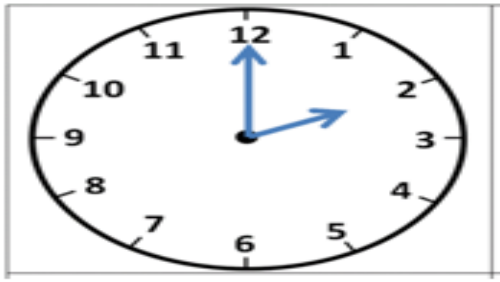

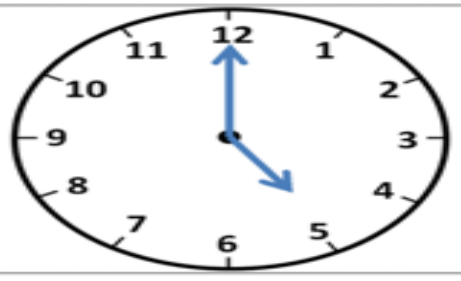

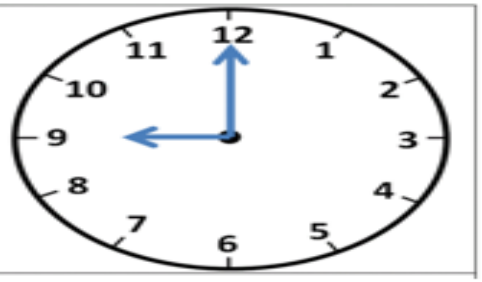

Read the time on the clocks and write the correct time in the box. Can you think of your own times to draw on the analogue clock and write the matching time?

O’clock

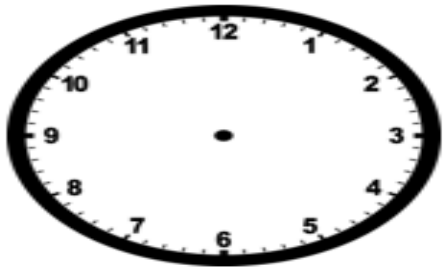

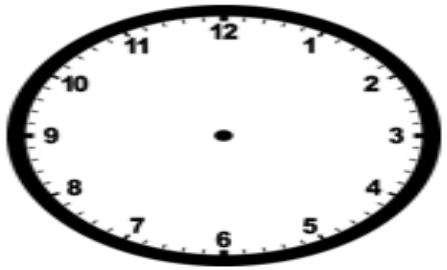

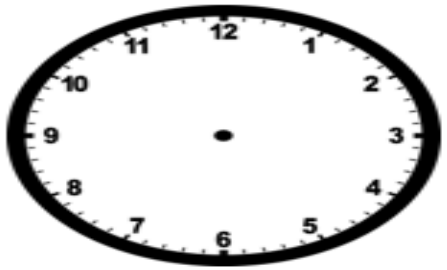

Can you draw the correct time on the clock. Try using two different colored pencils to help you with the hour and minute hand

O'clock

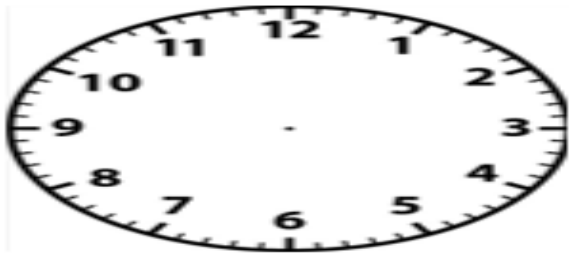

7 o'clock

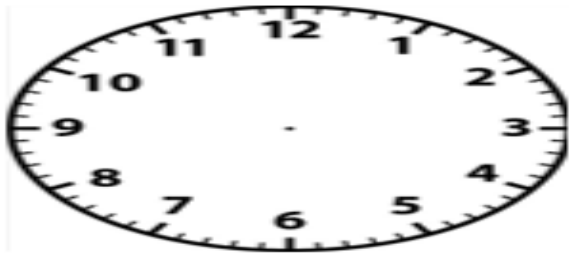

8 o'clock

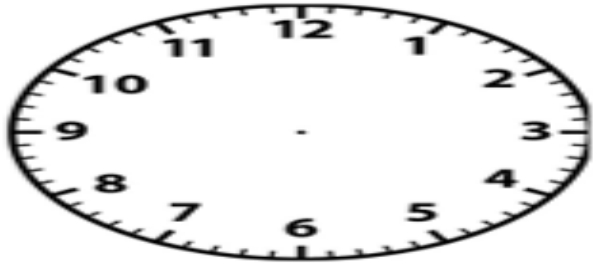

12 o'clock

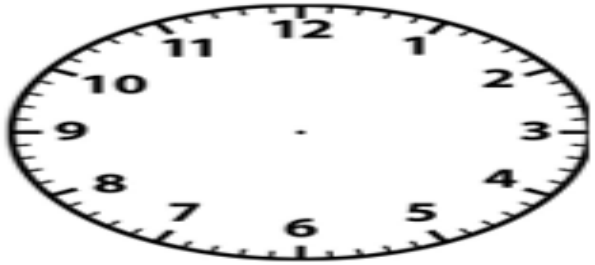

3 o'clock

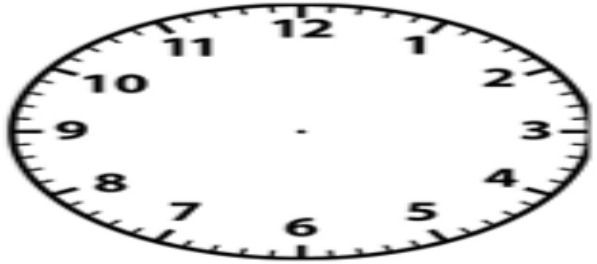

9 o'clock

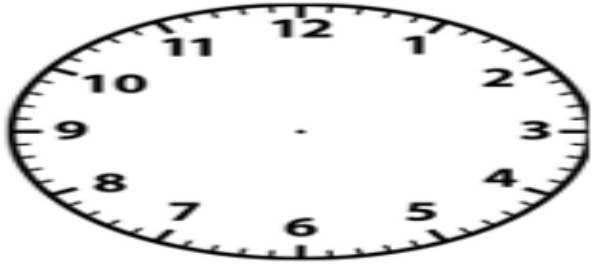