Name:..... Date:.....

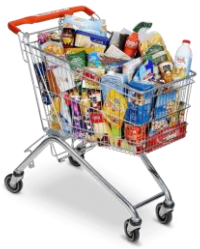

Giving Change

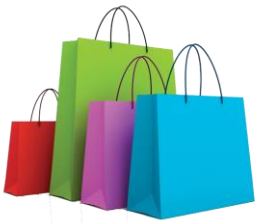

Look at the coin and the cost of the item.
Work out how much change would be given.

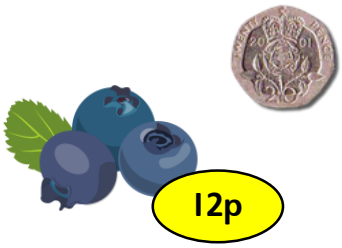

8p

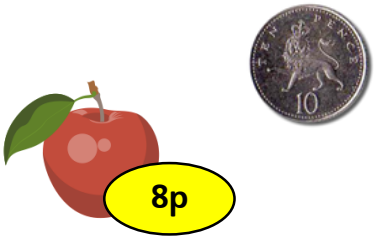

p

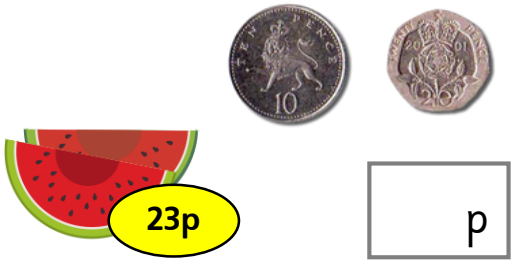

p

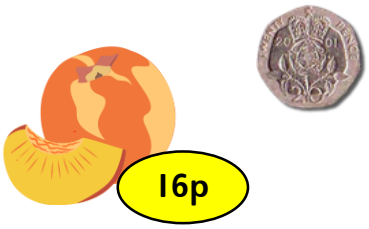

p

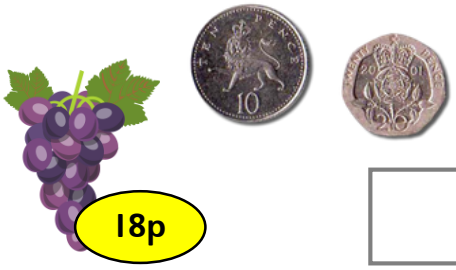

p

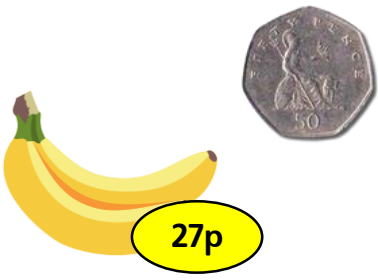

p

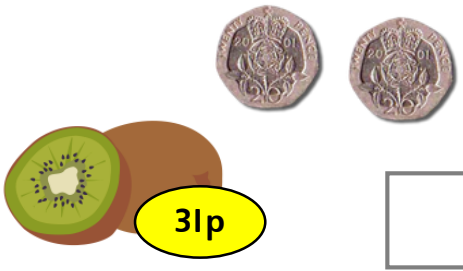

p

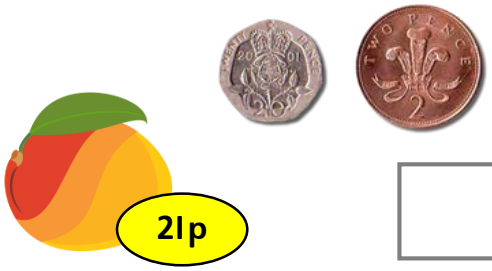

p

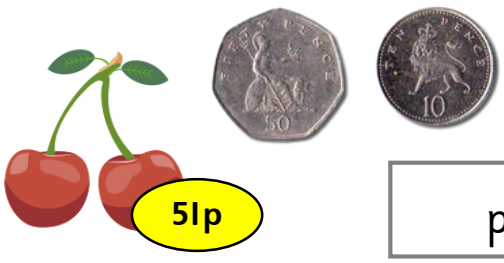

p

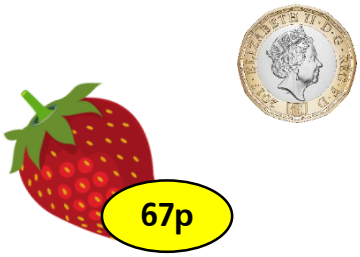

p

Missing Numbers on a Scale

What are the missing numbers on the scales?

a

10	20		40	50	60

b

6	9	12		18	21

c

16	14	12	10		6

d

25		35	40	45	50

e

6	8		12		16

f

100	95	90	85		

g

28	26		22		18